Plekwaarde tot 20

1A-K4-00001-2017

Voltooi.

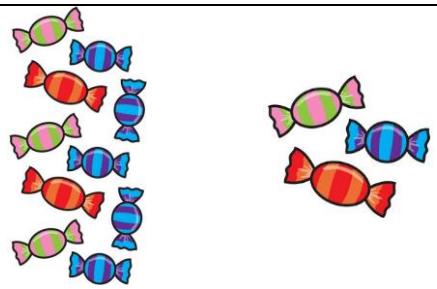

10 + 3 = _____

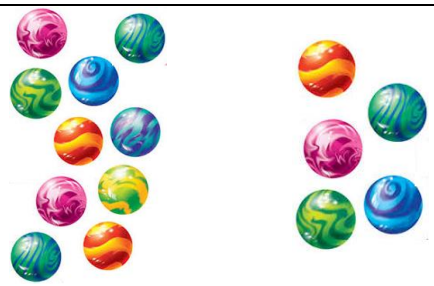

10 + _____ = _____

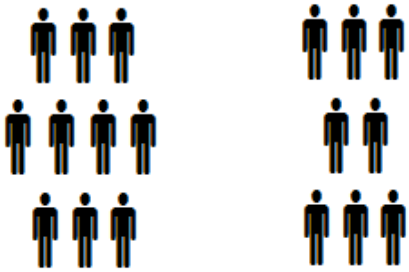

10 + _____ = _____

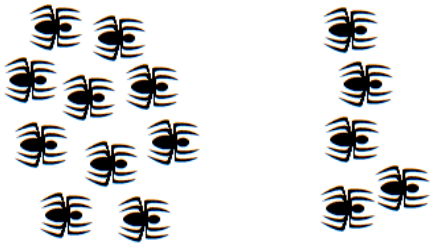

10 + _____ = _____

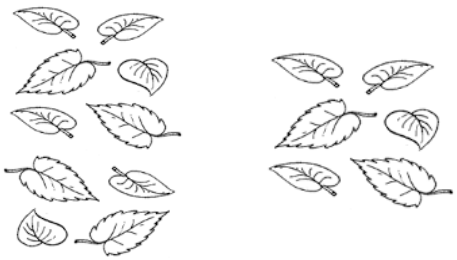

_____ + _____ = 16

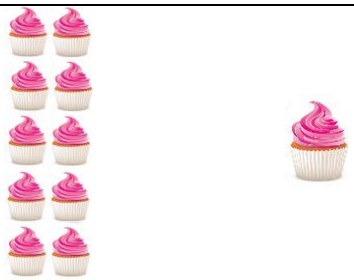

_____ + _____ = 11

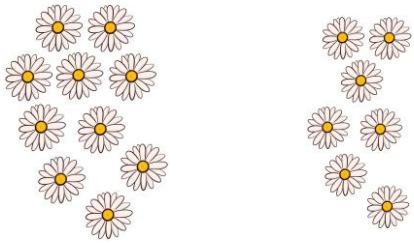

_____ + _____ = _____

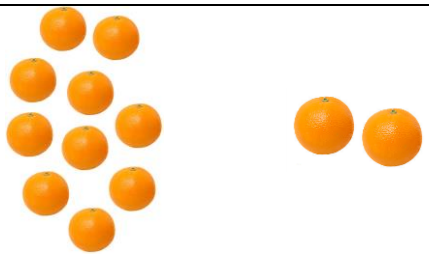

_____ + _____ = _____

12 = 10 + ☐

19 = 10 + ☐

15 = 10 + ☐

13 = ☐ + 3

17 = ☐ + 7

11 = ☐ + 1