Time in half-hours

2G-00002-2017

Write the time below each clock.

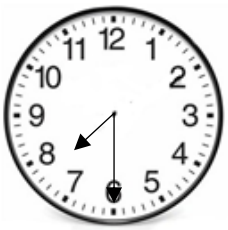	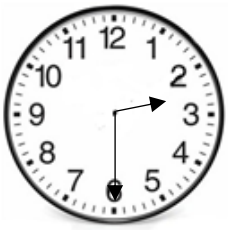	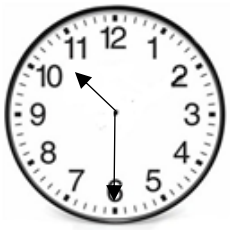
half past seven		
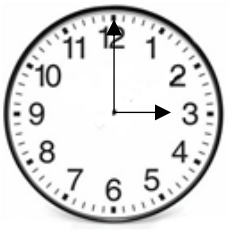	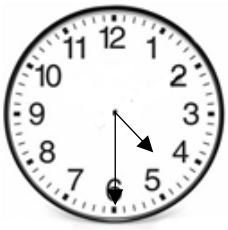	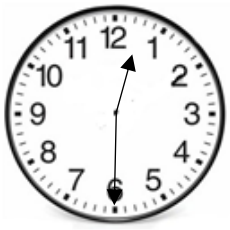
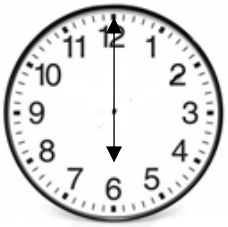	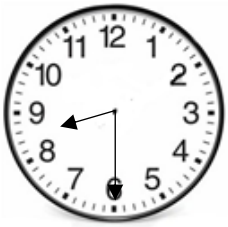	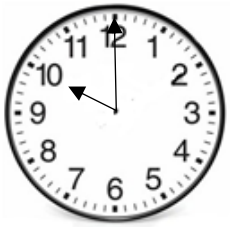

Draw the hands on the clock.

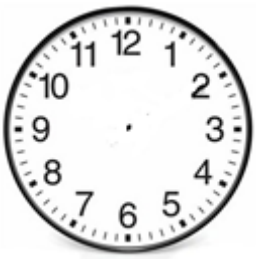	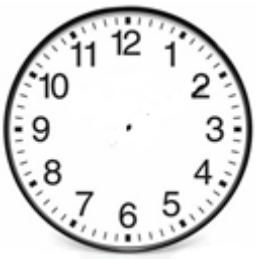	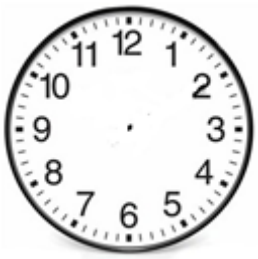
half past one	5 o’clock	half past eleven
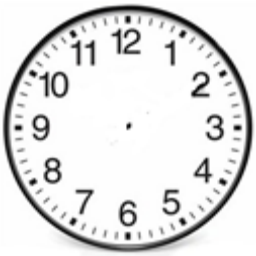	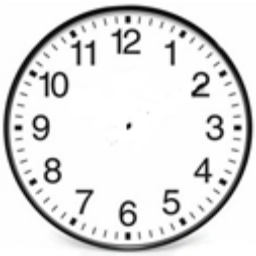	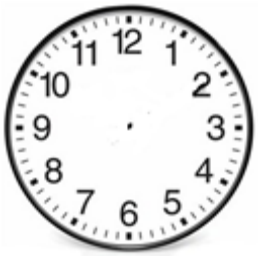
half past nine	half past six	12 o’clock